Tenths as decimals

1 Complete the table.

Representation	Words	Fraction	Decimal
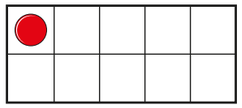	1 tenth		0.1
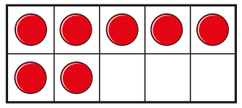		$\frac{7}{10}$	
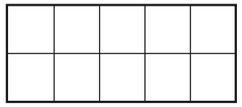			0.3
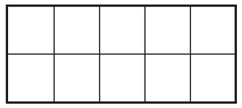	5 tenths		

2

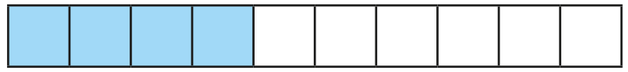

Match each bar model to the equivalent decimal.

0.8

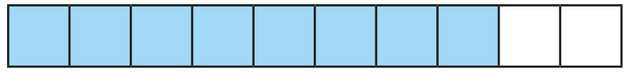

0.6

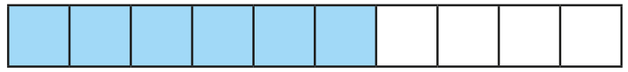

0.4

3 Mo is using a place value chart to represent numbers.

Write each number as a decimal.

a)

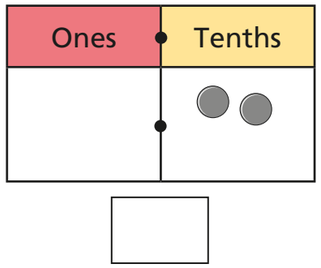

b)

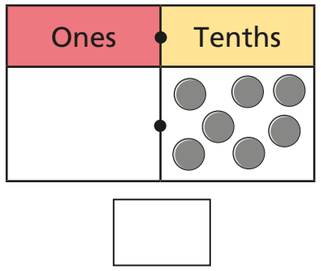

c)

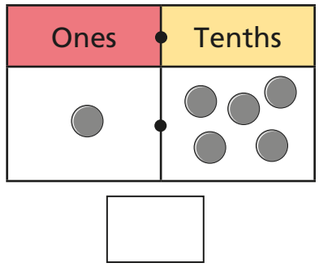

d)

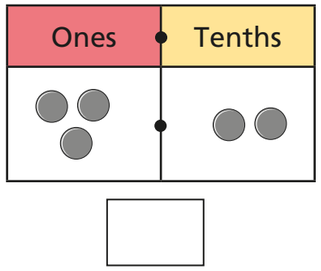

4 Draw counters to represent the numbers.

a) 0.3

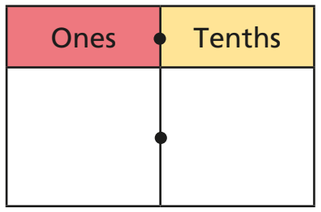

b) 3

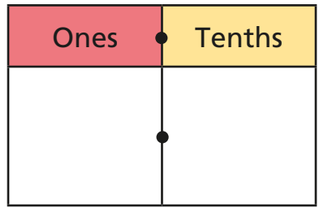

c) 1.3

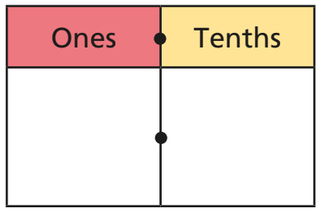

d) 3.1

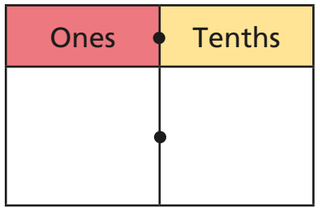

© White Rose Maths 2019

5 Continue the pattern.

$\frac{1}{10}$	0.2	3 tenths	$\frac{4}{10}$	0.5
6 tenths				

6

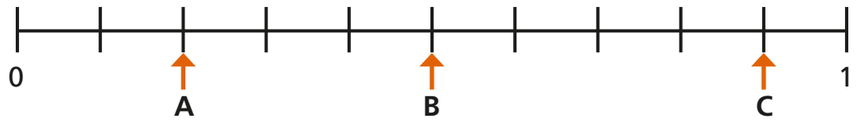

What decimal is each arrow pointing to?

A = ☐ B = ☐ C = ☐

7 Estimate the position of the decimals on the number lines.

a)

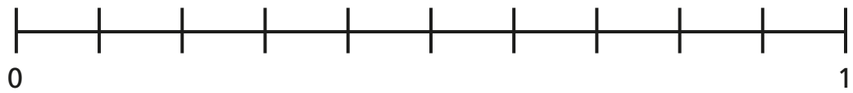

0.1 0.5 0.8

b)

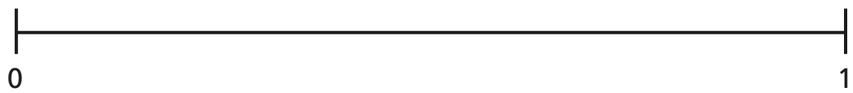

0.4 0.7 0.9

c)

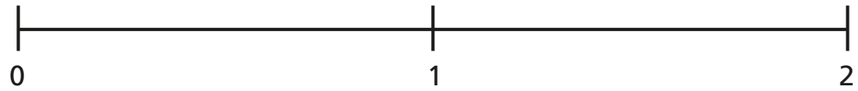

0.6 1.2 1.7

8 Complete the statements.

a) $0.2 > \frac{\square}{10}$

b) $0.8 < \frac{\square}{10}$

c) ☐ tenths = 0.7

d) ☐ $= \frac{12}{10}$

Is there more than one answer for each?

9

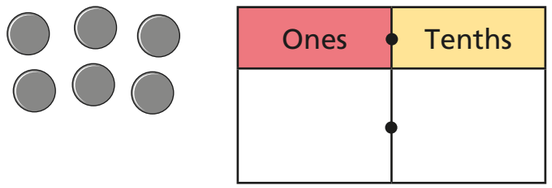

Aisha places 6 counters onto this place value chart.

List all the possible numbers she could represent.

© White Rose Maths 2019