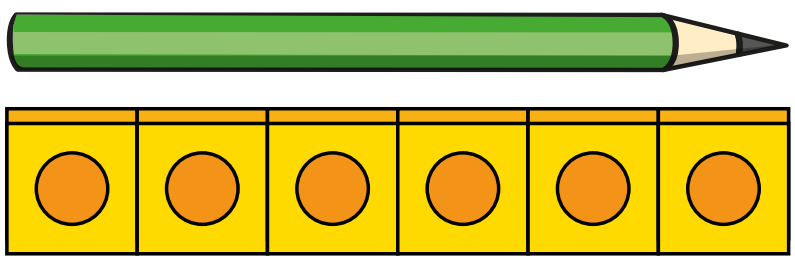


Measure length (1)

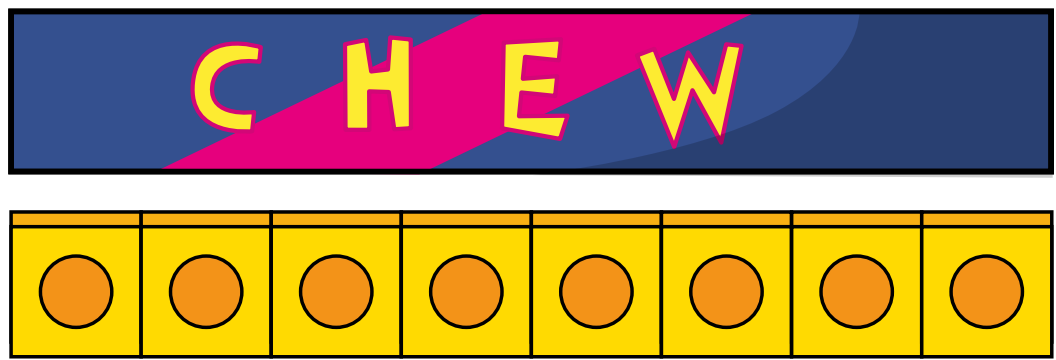
I How long is each object?

a)



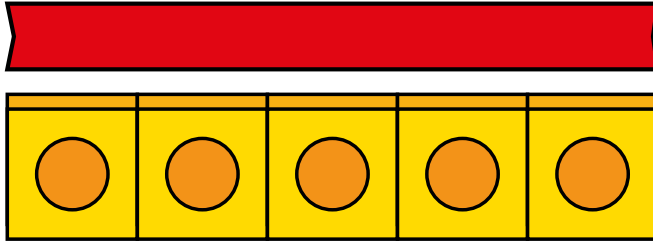
The pencil is cubes long.

b)



The chew bar is cubes long.

c)




The ribbon is 5 cubes long.

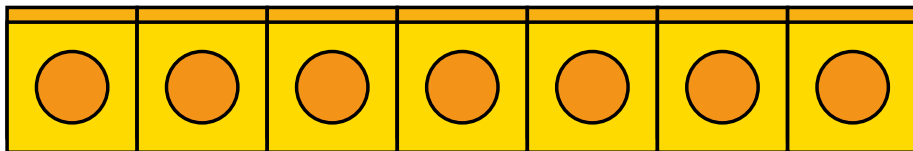
d) Use cubes to measure some objects in your classroom.



2



The pen is
7 cubes long.





Do you agree with Rosie? No

Talk about it with a partner.



3 Tommy is measuring objects.



The car and the crayon are the same length.

Do you agree with Tommy? No

4 Measure objects in your classroom with these items.

- cubes
- hands
- sticks

Which object is the longest?

Which is the shortest?

How do you know?

