Introduce weight and mass

1 Which object is heavier?

Tick your answer.

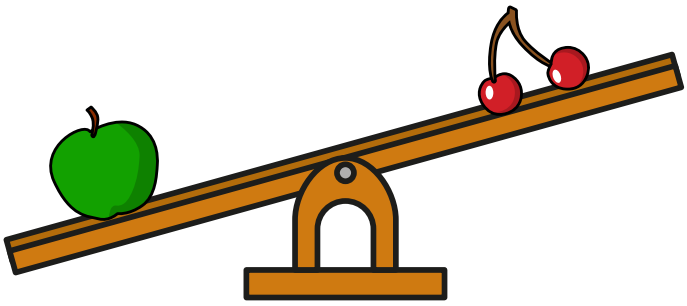

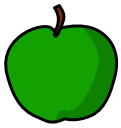

☐

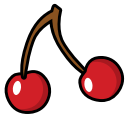

☐

How do you know?

2 Which object is lighter?

Tick your answer.

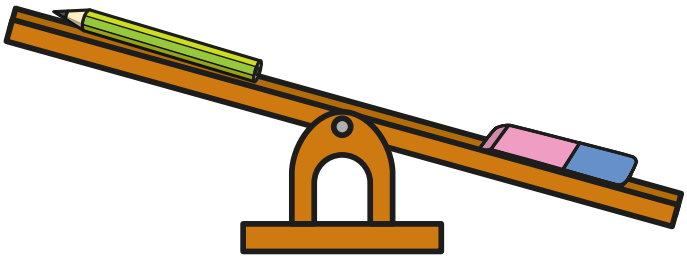

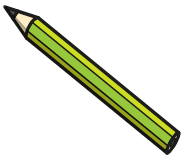

☐

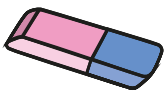

☐

How do you know?

3

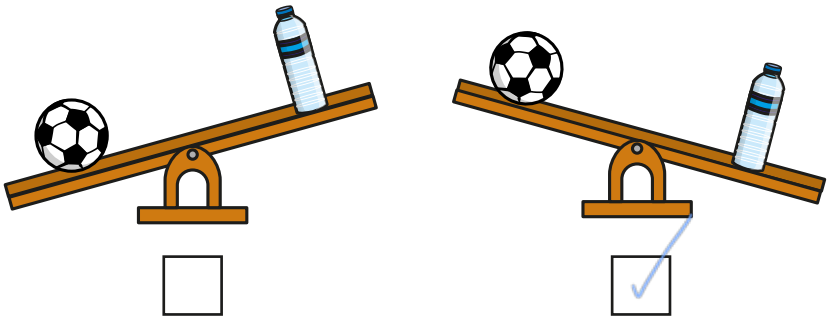

The ball is lighter than the bottle.

Tick the picture that shows this.

4 Choose a phrase to complete the sentences.

more than | less than | the same as

a)

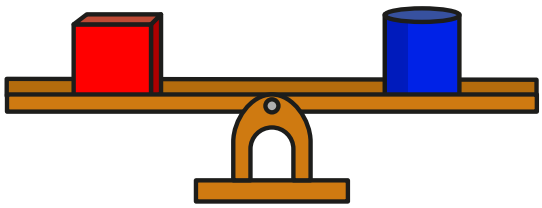

The cube weighs the same as the cylinder.

b)

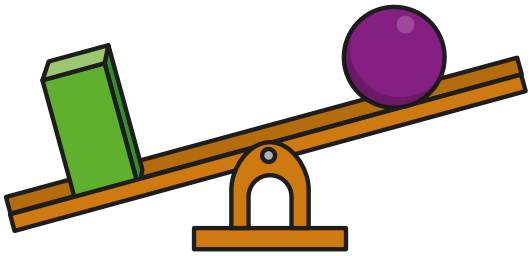

The cuboid weighs more than the sphere.

© White Rose Maths 2019