Multiply 3-digits by 2-digits

1 Complete the multiplications.

a) 13 × 3 = ☐

13 × 30 = ☐

b) 130 × 2 = ☐

130 × 20 = ☐

c) 25 × 4 = ☐

25 × 40 = ☐

d) 204 × 4 = ☐

204 × 40 = ☐

2 Complete the multiplications.

a)

			2	3	1	
	×			1	3	
			6	9	3	
		2	3	1	0	
		☐	☐	☐	☐	

(231 × 3)

(231 × 10)

b)

				5	1	2	
	×				2	4	
			2_2	0	4	8	
		1_1	0	2	4	0	
		☐	☐	☐	☐	☐	

(☐ × ☐)

(☐ × ☐)

3 Brett is calculating 216 × 23

		2	1	6
×			2	3
	6	4_1	8	0
		4	3_1	2
	6	9_1	1	2

What mistake has Brett made?

What is the correct answer?

☐

4 Complete the multiplications.

a) 142 × 31 = ☐

b) 337 × 46 = ☐

c) 214 × 53 = ☐

d) 24 × 183 = ☐

© White Rose Maths 2019

5 Some children are asked to work out 308 × 19

a) Which is the best estimate to use to check their answers?

Circle your choice and work out the answer to your estimate.

300 × 10 **300 × 20** **310 × 20** **300 × 19**

estimate answer = ☐

b) Explain the reasons for your choice.

c) Here are answers given by three children.

Nijah	28,028	Filip	5,852	Whitney	2,080

From your estimate, who do you think is correct? _____

d) Work out the correct answer.

☐

e) What mistakes might the others have made?

6 A football pitch is 128 m long and 52 m wide.

a) What is the area of the pitch?

☐

b) A field is 25,000 m².

How many football pitches could fit in it?

☐

7 Write >, < or = to complete each statement.

a) 146 × 64 ◯ 164 × 46

135 × 53 ◯ 153 × 35

b) What do you notice?

Does this always happen?

8

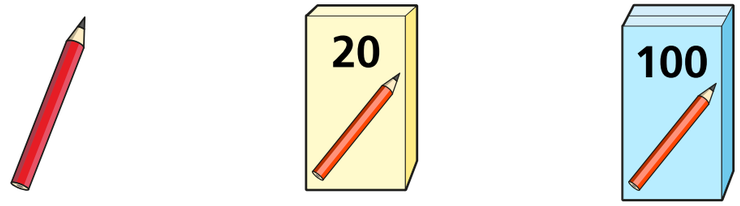

Miss Rose is ordering some pencils.

She orders 17 of pack A, 14 of pack B and 4 of pack C.

Pack A **Pack B** **Pack C**

How many pencils does Miss Rose order?

☐

Each pencil costs 16p.

How much does Miss Rose spend on pencils?

☐

© White Rose Maths 2019