1

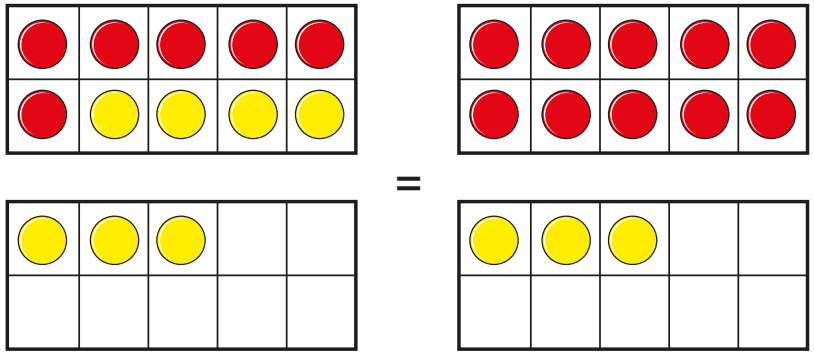

The ten frames show that 6 + 7 is the same as 10 + 3

Use counters to show that 5 + 6 is the same as 10 + 1

2 Complete the additions.

Use ten frames to help you.

a) 8 + 3 = 10 + ☐

b) 9 + 7 = 10 + ☐

c) 7 + 5 = 10 + ☐

d) 6 + 8 = 10 + ☐

3 Use number bonds to complete the additions.

The first one has been done for you.

a)

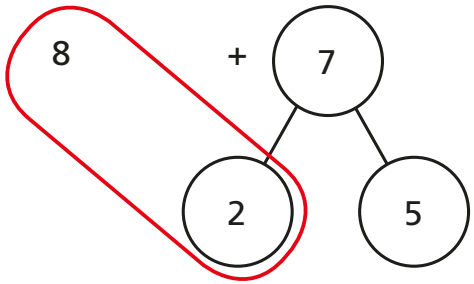

10 + 5 = 15

b)

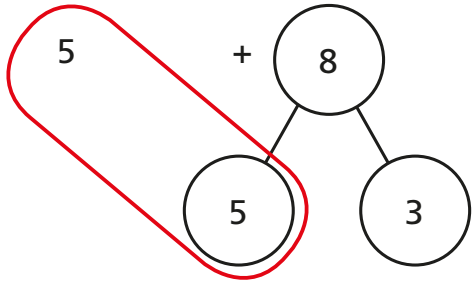

10 + 3 = ☐

c)

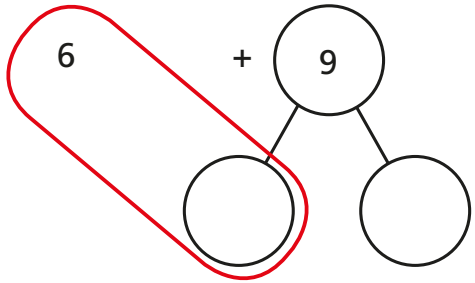

☐ + ☐ = ☐

© White Rose Maths 2019