1 Tick the number sentences that are true.

Use cubes or counters to help you.

a) 12 is more than 13

b) 33 is less than 41

c) 2 tens and 8 ones is equal to twenty-eight

d) 40 + 8 is more than 30 + 9

e) Thirty-one is less than 3 tens

2 Write the missing phrase.

greater than | less than | equal to

a) 22 is _____ 29

b) 41 is _____ 4 tens

c) Forty-six is _____ 40 + 3

d) 40 + 8 is _____ one more than 47

3 Write <, > or = in each circle.

24 ◯ 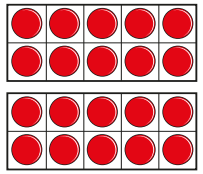

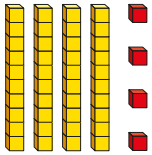 ◯ 3 tens and 14 ones

4 Complete the table.

Write or draw your answers.

	is more than	
	=	
	>	
	is less than	
	is equal to	

© White Rose Maths 2019