1 Complete the number tracks.

a)

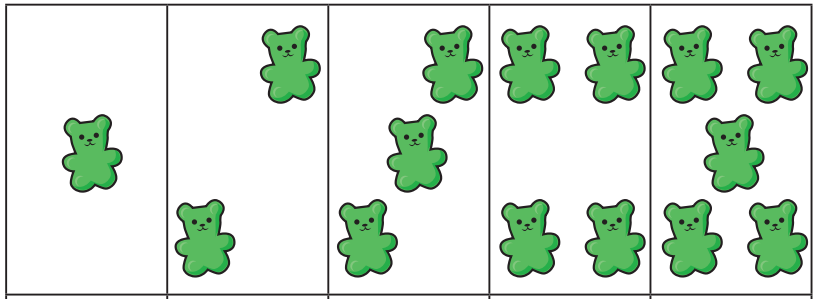

1	2			

b)

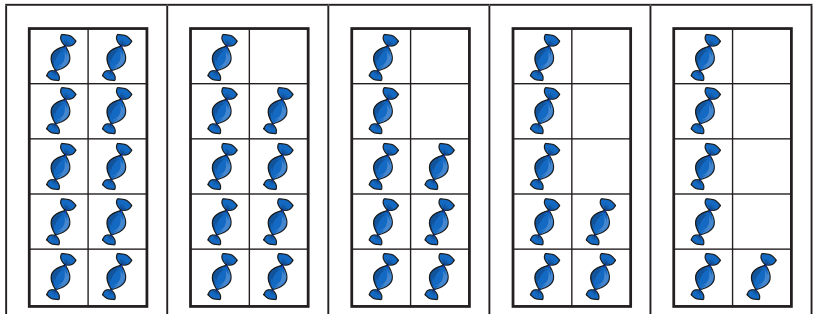

10	9			

c)

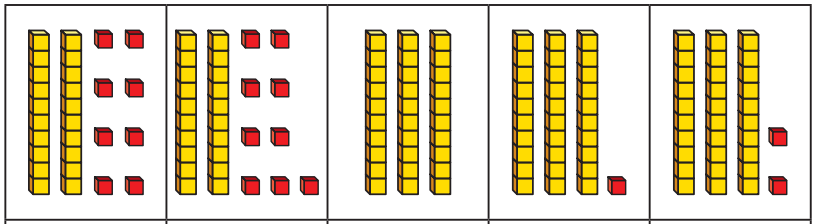

28	29			

d)

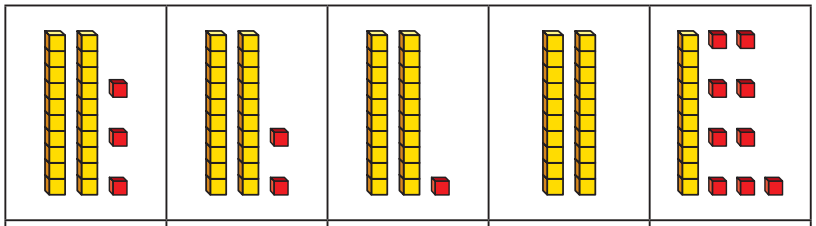

23				

2 Complete the number tracks.

a)

17	18	19							

b)

41	42	43							

© White Rose Maths 2020

c)

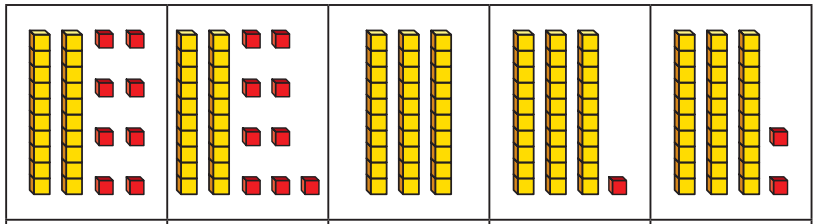

28	29			

d)

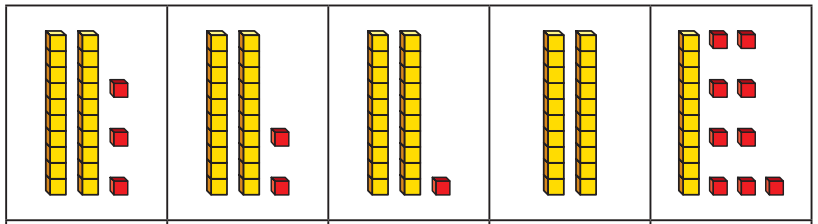

23				

2 Complete the number tracks.

a)

17	18	19							

b)

41	42	43							

c)

9	8	7							

d)

36	35	34							

3 **a)** Which number comes **before** 14?

b) Which number comes **after** 32?

c) What are the next two numbers **after** 29?

4 Complete the number track.

				24	23				

© White Rose Maths 2020