1

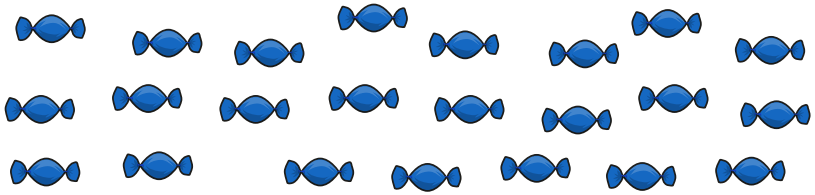

a) How many sweets are there?

b)

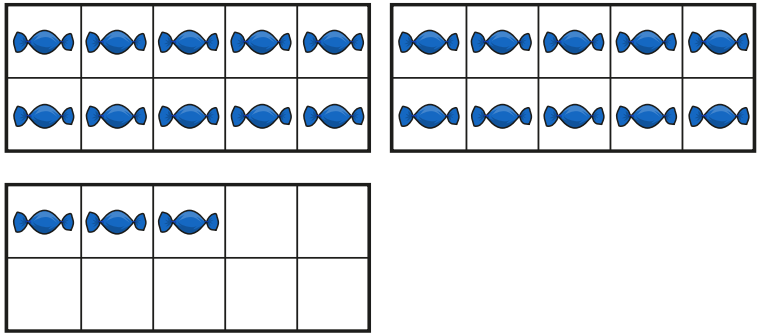

How many sweets are there?

c) Which were easier to count? Why?

2

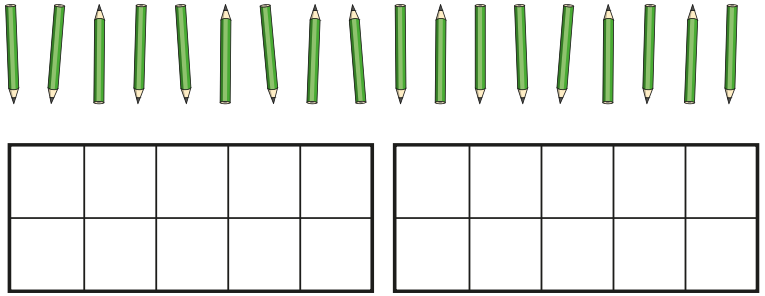

a) Draw counters to show how many pencils there are.

b) Complete the sentence.

There are ☐ pencils.

c) How do you know you have counted them all?

3

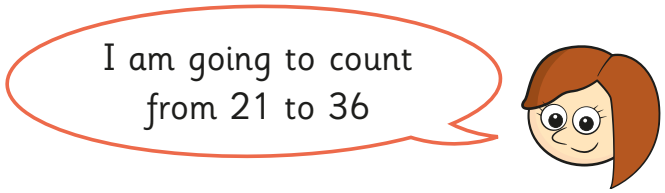

Will Rosie say the number 29?

How do you know?

© White Rose Maths 2019