Order numbers within 50

1 **a)** What are the numbers?

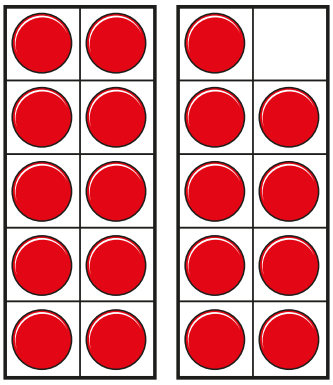

19

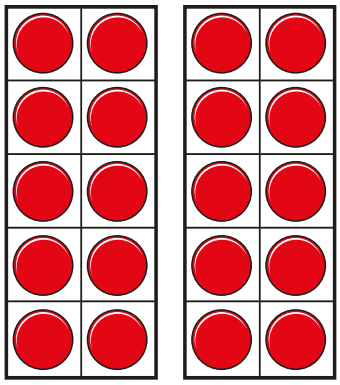

20

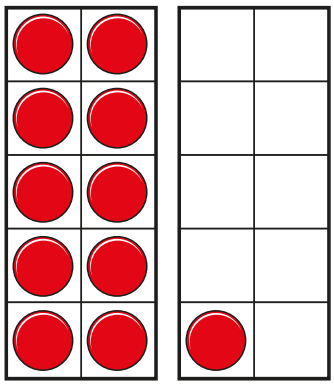

11

Write the numbers in order.

Start with the smallest number.

smallest | | greatest

11 | 19 | 20

b)

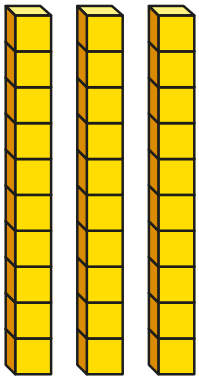

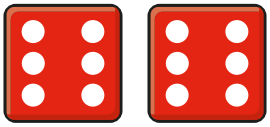

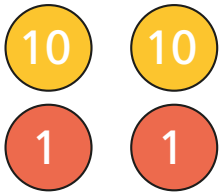

What are the numbers?

30	12	22

Write the numbers in order.

Start with the smallest number.

smallest greatest

12	22	30

2 Write the numbers in order.

Start with the smallest number.

a)

36	**31**	**32**

smallest greatest

31	32	36

b)

39	49	29

smallest | | greatest

29	39	49

3 Write the numbers in order.

Start with the greatest number.

17	41	28

greatest | | smallest

41	28	17

4 Complete the number sentence.

e.g.

2 tens and 3 ones < 30 < forty-one

Is there more than one answer?

© White Rose Maths 2019