1 Complete the part-whole model for each picture.

a)

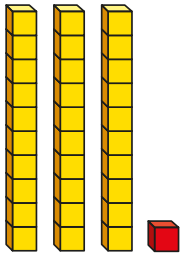

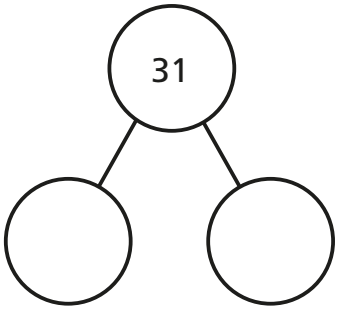

b)

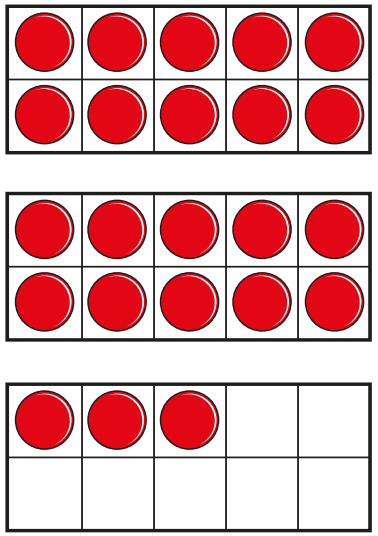

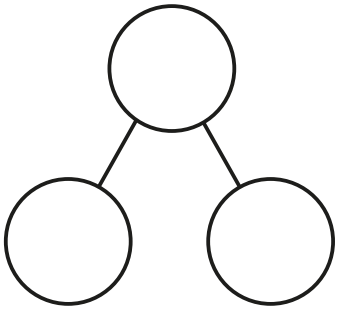

c)

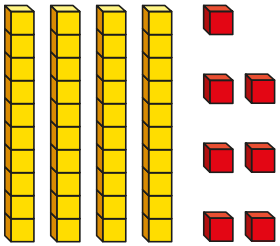

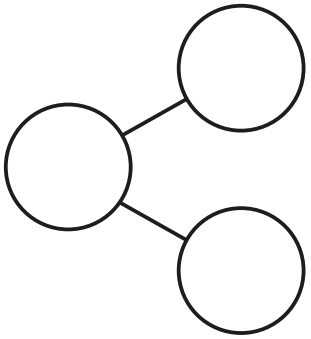

2 Make these numbers with counters or cubes.

a) 16 **b)** twenty-one **c)** 43

3 Draw a picture to match each part-whole model.

a)

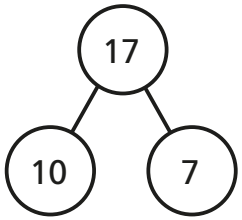

b)

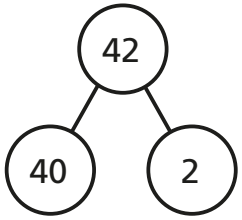

c)

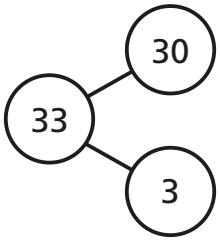

4

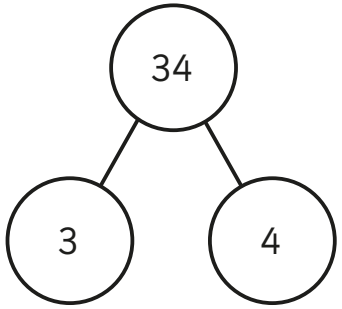

Mo has filled in this part-whole model.

What mistake has Mo made?

© White Rose Maths 2019