Divide by 10

1

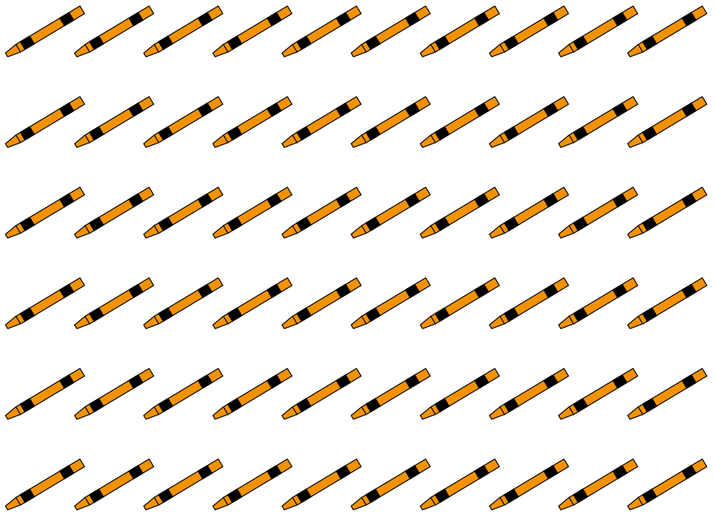

Here are some crayons.

A pack holds 10 crayons.

How many packs can be made?

Complete the sentences.

There are 60 crayons.

There are 10 crayons in a pack.

60 ÷ 10 = 6

6 packs can be made.

2

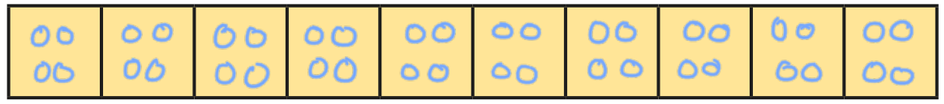

Share 40 counters equally between 10 groups.

Complete the division.

40 ÷ 10 = 4

3

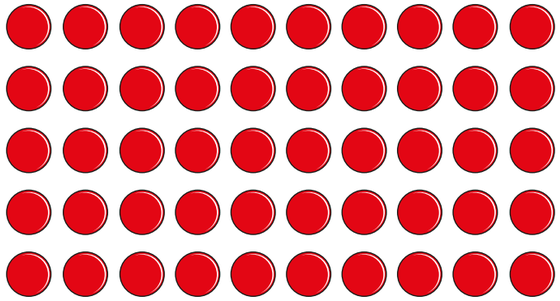

Use the array to complete the fact family.

5 × 10 = 50

10 × 5 = 50

50 ÷ 5 = 10

50 ÷ 10 = 5

© White Rose Maths 2019

4 Write the missing numbers.

a) 70 ÷ 10 = 7

b) 80 ÷ 10 = 8

c) 1 ten ÷ 10 = 1

d) 2 tens ÷ 10 = 2

e) 60 ÷ 10 = 6

5 Rosie has these number cards.

4	10	40

Complete the number sentences using only these numbers.

40 ÷ 10 = 4

4 × 10 = 40

Are there any other ways to complete the sentences?

6 Tommy has 100 stickers for his sticker book.

He can fit 10 stickers on each page.

How many pages can Tommy fill?

100 ÷ 10 = 10

Tommy can fill 10 pages.

7

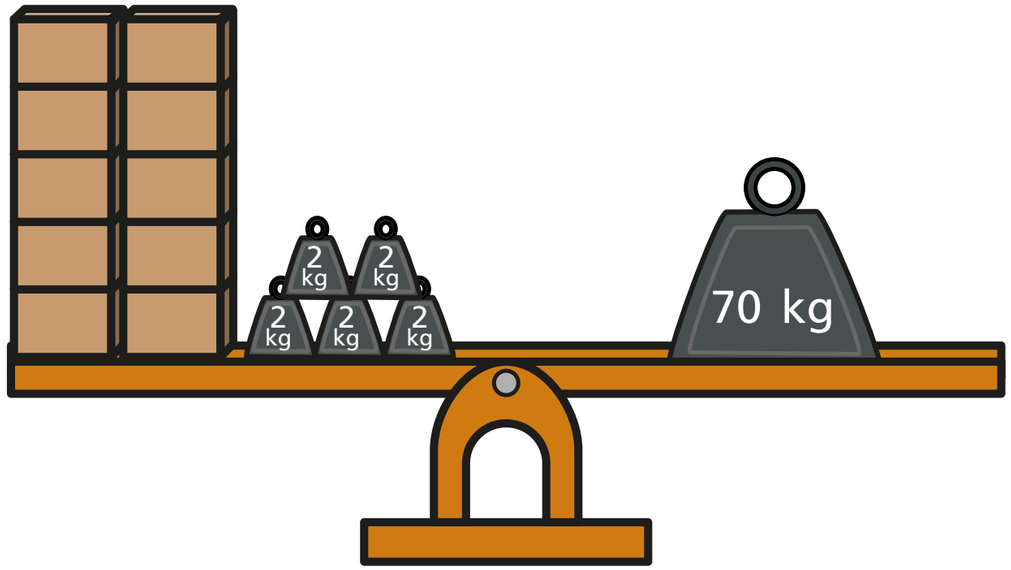

What is the mass of one of the boxes?

6kg

© White Rose Maths 2019