Divide by 5

1

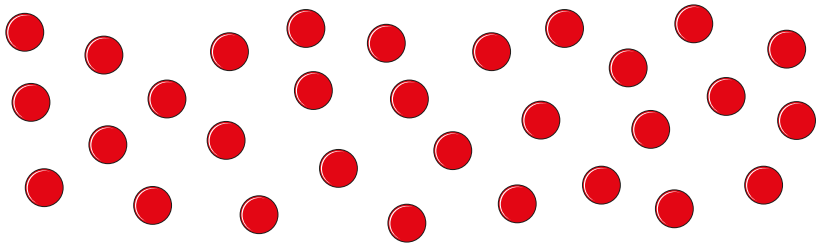

Here are some counters.

a) Draw circles around groups of 5

b) Complete the sentences.

There are 30 counters.

There are ☐ counters in each group.

There are ☐ groups.

30 ÷ 5 = ☐

☐ × 5 = 30

2

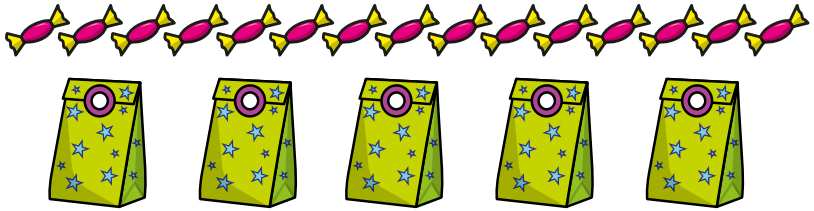

Share the sweets between the party bags.

There are ☐ sweets.

There are ☐ party bags.

There are ☐ sweets in each bag.

15 ÷ ☐ = ☐

3 Complete the number sentences for each array.

a)

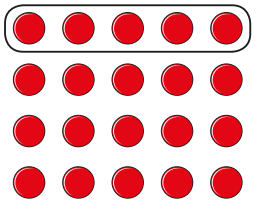

☐ × 5 = 20

20 ÷ 5 = ☐

b)

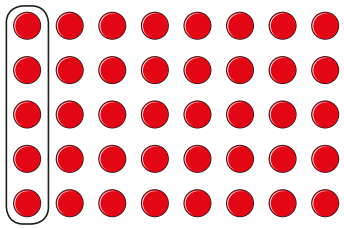

☐ × 5 = ☐

☐ ÷ 5 = ☐

© White Rose Maths 2019

2

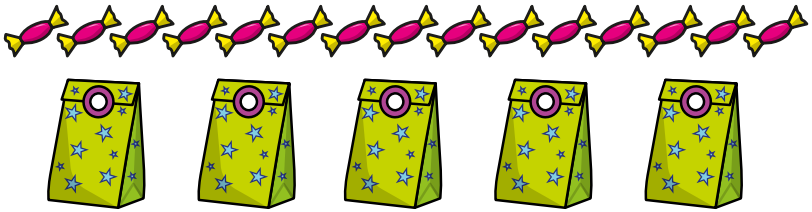

Share the sweets between the party bags.

There are ☐ sweets.

There are ☐ party bags.

There are ☐ sweets in each bag.

15 ÷ ☐ = ☐

3 Complete the number sentences for each array.

a)

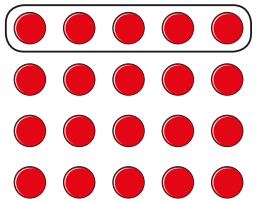

☐ × 5 = 20

20 ÷ 5 = ☐

b)

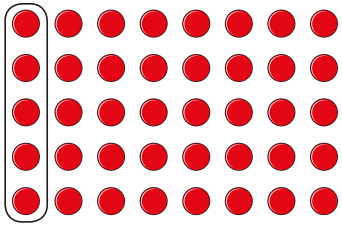

☐ × 5 = ☐

☐ ÷ 5 = ☐

4 Draw an array to show that 10 ÷ 5 = 2

5 A boat can fit 5 people.

Work out how many boats are needed for 45 people.

6 Complete the divisions.

a) 15 ÷ 5 = ☐

b) 25 ÷ 5 = ☐

c) 50 ÷ 5 = ☐

d) 60 ÷ 5 = ☐

e) ☐ ÷ 5 = 7

f) ☐ ÷ 5 = 11

g) ☐ ÷ 5 = 8

h) ☐ ÷ 5 = 0

7

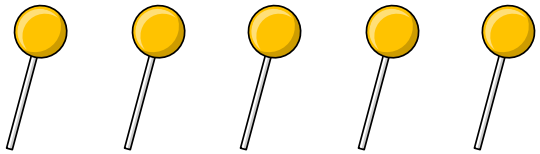

Annie buys 5 lollipops.

This costs her 50p.

How much do 2 lollipops cost?

© White Rose Maths 2019