Draw pictograms (1–1)

1

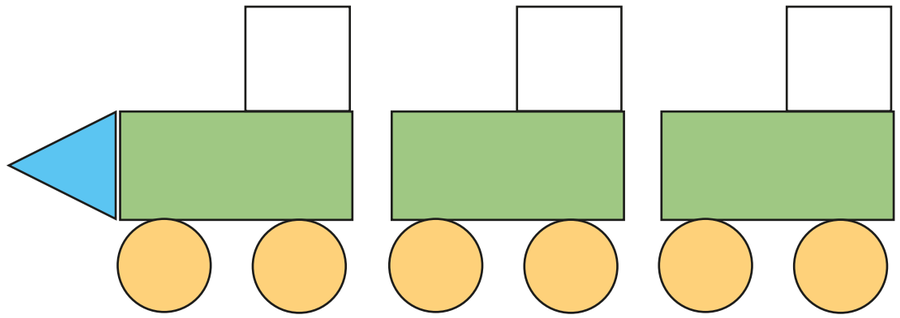

Some children make a picture using shapes.

a) Complete the pictogram to show how many of each shape they have used.

Shape	
Square	X X X
Rectangle	X X X
Circle	X X X X X X
Triangle	X

Key

X = 1 shape

b) What do you notice about the number of squares and the number of rectangles?

2

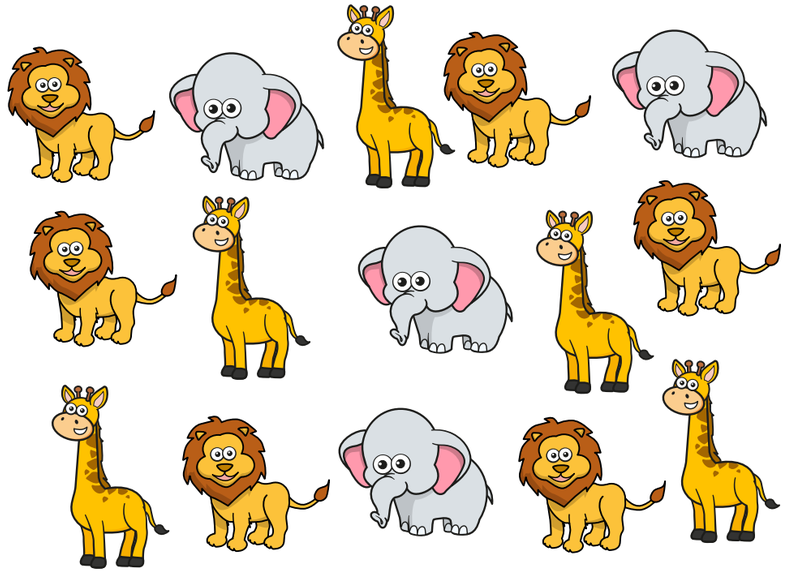

There are some animals in a zoo.

a) Complete the pictogram to show how many of each animal there are.

Animal	
Lion	○ ○ ○ ○ ○ ○
Elephant	○ ○ ○ ○
Giraffe	○ ○ ○ ○ ○

Key

○ = 1 animal

b) How did you complete the pictogram? Compare with a partner.

© White Rose Maths 2019

3 Pencils, rubbers and rulers have been mixed up in a tub.

The tally chart shows how many of each item there are.

Item	Tally
pencils	IIII
rubbers	~~IIII~~ IIII
rulers	~~IIII~~ I

a) Use the tally chart to complete the pictogram.

Item	
Pencils	○ ○ ○ ○
Rubbers	○ ○ ○ ○ ○ ○ ○ ○ ○
Rulers	○ ○ ○ ○ ○ ○

Key

○ = 1 item

b) Mo draws a pictogram for the same items.

Here is his pictogram.

Item	
Pencils	○ ○ ○ ○
Rubbers	○ ○ ○ ○ ○ ○ ○ ○ ○
Rulers	▢ ▢ ▢ ▢ ▢ ▢

What mistakes has Mo made?

How could his pictogram be improved?

4 There are some flowers in a garden.

- There are 4 sunflowers.
- There is 1 less daffodil than there are sunflowers.
- There are twice as many daisies as daffodils.
- There is the same number of tulips as daffodils.

a) Complete the pictogram.

Key

= 1 flower

Flower	
Sunflowers	
Daffodils	
Daisies	
Tulips	

b) How many flowers are in the garden in total?

16

© White Rose Maths 2019