Count sides on 2D shapes

1 Complete the sentences to describe the shapes.

a) 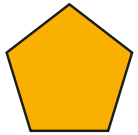

A pentagon has ☐ sides.

b) 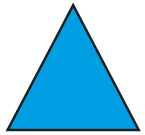

A triangle has ☐ sides.

c) 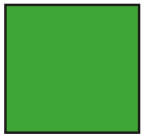

A _____ has ☐ sides.

d) 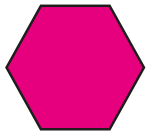

A _____ has ☐ sides.

2

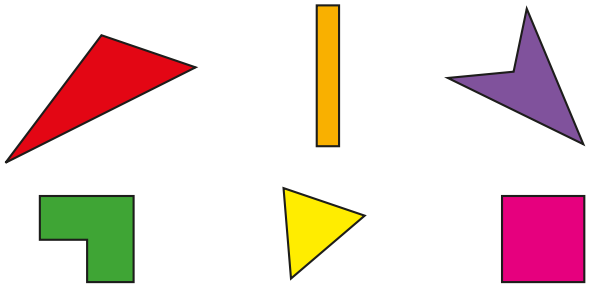

Which shapes have 4 sides?

Did your partner choose the same shapes?

3

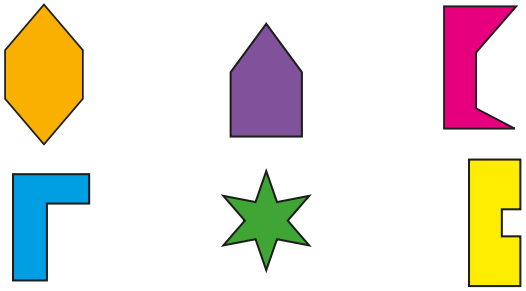

Which shapes have 6 sides?

Compare answers with a partner.

4 Complete the table.

Name	Shape	Number of sides
	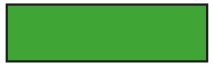	
		3
pentagon		
		6
square		
		8
	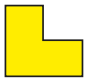	

© White Rose Maths 2019

3

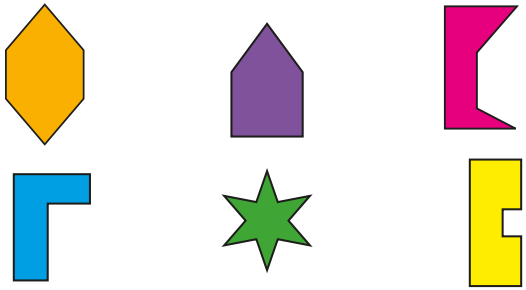

Which shapes have 6 sides?

Compare answers with a partner.

4 Complete the table.

Name	Shape	Number of sides
	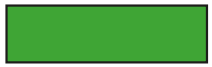	
		3
pentagon		
		6
square		
		8
	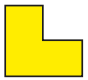	

5

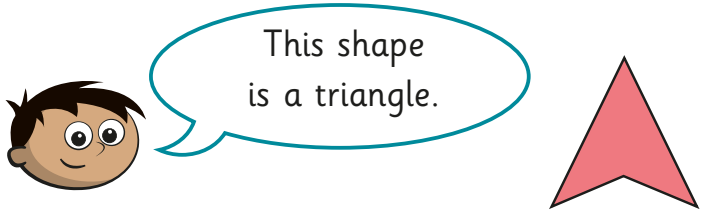

Is Amir correct?

How do you know?

6

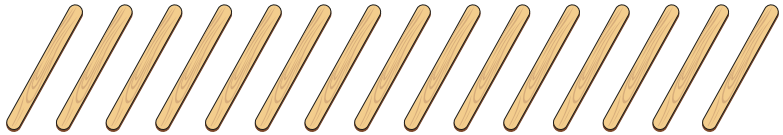

Use 15 lolly sticks to make three shapes.

Draw your shapes.

Did your partner make the same shapes?

What happens if you use more or fewer lolly sticks?

© White Rose Maths 2019