Count sides on 2D shapes

1 Complete the sentences to describe the shapes.

a)

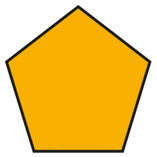

A pentagon has 5 sides.

b)

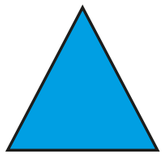

A triangle has 3 sides.

c)

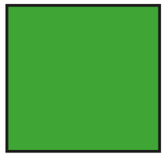

A square has 4 sides.

d)

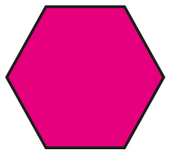

A hexagon has 6 sides.

2

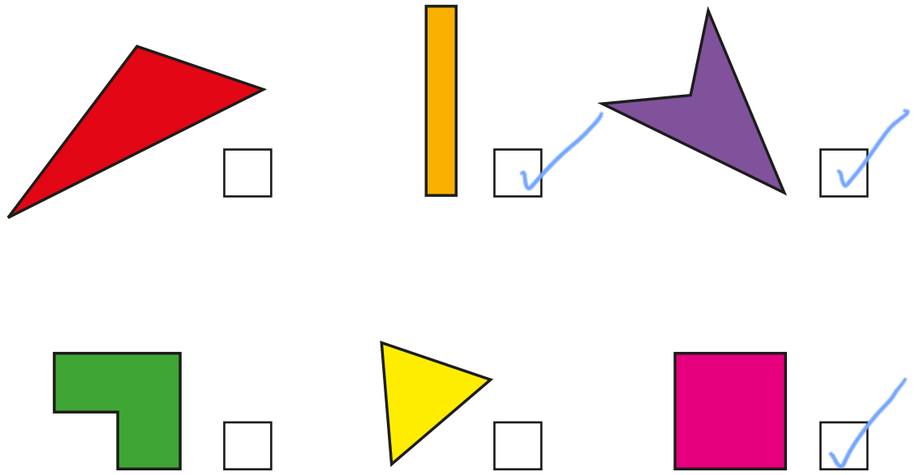

Tick the 4-sided shapes.

Did your partner tick the same shapes?

3

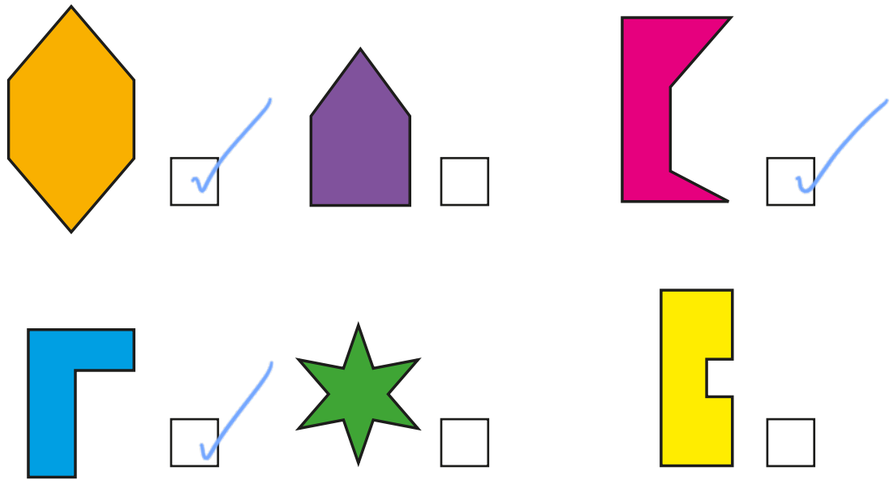

Tick the 6-sided shapes.

Compare answers with a partner.

© White Rose Maths 2019

4 Complete the table.

Name	Shape	Number of sides
rectangle	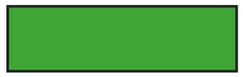	4
triangle	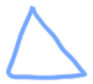	3
pentagon	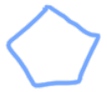	5
hexagon	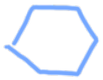	6
square	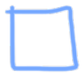	4
octagon	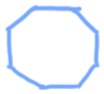	8
hexagon	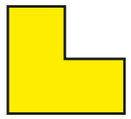	6

5

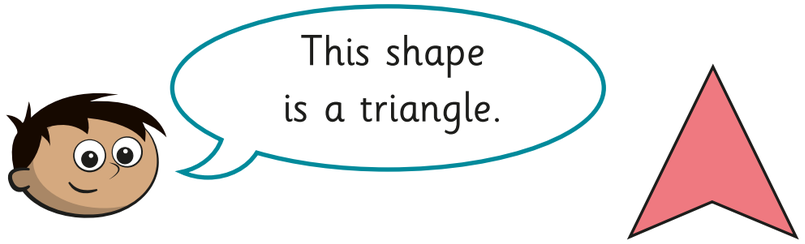

Is Amir correct? No

How do you know?

6

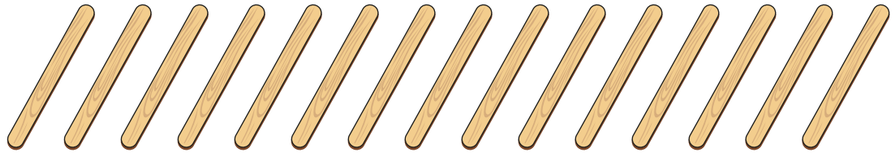

Use 15 lolly sticks to make three shapes.

Draw your shapes.

e.g.

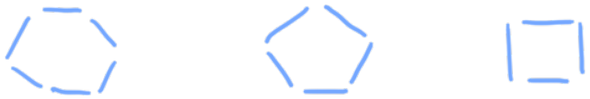

Did your partner make the same shapes?

What happens if you use more or fewer lolly sticks?

© White Rose Maths 2019