Draw 2D shapes

1. Draw two different squares.

2. Draw three different rectangles.

3. Draw three different triangles.

4. Draw three different hexagons.

5. Compare all the shapes you have drawn with a partner. What differences can you see?

6.

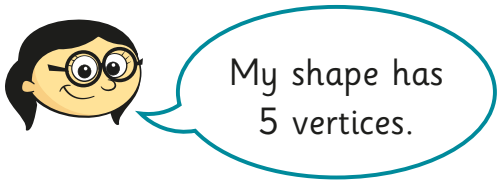

Annie is drawing a 2D shape.

Draw Annie's shape.

Is there more than one answer?

7.

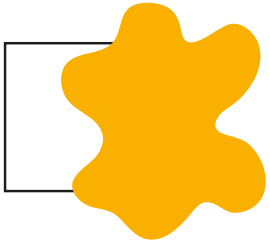

Teddy has drawn a 2D shape.

He has spilt ink on his drawing.

What could Teddy's shape be?

What shape can it **not** be?

How do you know?

8.

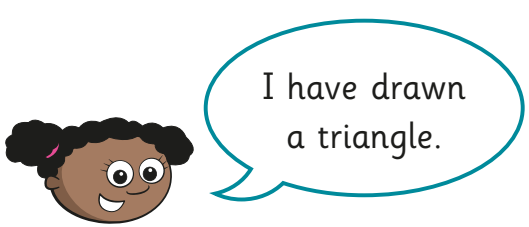

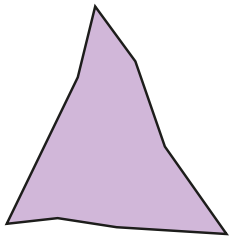

Do you agree with Whitney?

Why?

9. Follow the instructions.

Draw your answer on a squared grid.

- Draw a rectangle in the centre of the grid.
- Draw a square inside the rectangle.
- Draw a hexagon below the rectangle.
- Draw a triangle above the rectangle.

Make up some instructions like this for a partner.

© White Rose Maths 2019