Add money

1 Complete the part-whole models.

a)

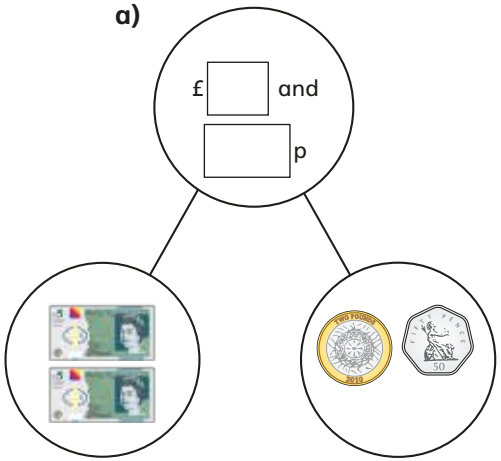

b)

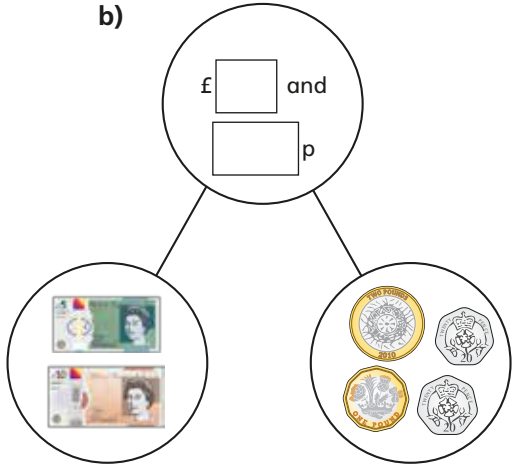

2

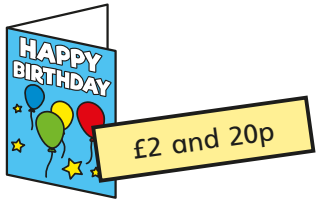

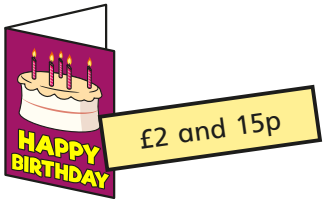

Dora buys two birthday cards.

Complete the sentences to show how much money Dora spends.

£ ☐ + £ ☐ = £ ☐

☐ p + ☐ p = ☐ p

Dora spends £ ☐ and ☐ p.

3 Complete the number sentences.

a) £3 and 12p + £5 and 12p = £ ☐ and ☐ p

b) £3 and 30p + £5 and 30p = £ ☐ and ☐ p

c) £3 and 50p + £5 and 50p = £ ☐ and ☐ p

d) £4 and 50p + £5 and 50p = £ ☐ and ☐ p

What do you notice?

4 Brett has £6 and 55p.

Aisha has £2 and 55p.

How much money do they have altogether?

5

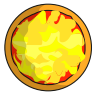

Annie and Alex are having pizza for lunch.

Tomato pizza	£5 and 40p
Vegetable pizza	£7 and 75p
Potato wedges	£1 and 79p
Cheese bites	£2 and 83p

a) Annie orders a tomato pizza and cheese bites.
How much does it cost?

© White Rose Maths 2019

3 Complete the number sentences.

a) £3 and 12p + £5 and 12p = £ ☐ and ☐ p

b) £3 and 30p + £5 and 30p = £ ☐ and ☐ p

c) £3 and 50p + £5 and 50p = £ ☐ and ☐ p

d) £4 and 50p + £5 and 50p = £ ☐ and ☐ p

What do you notice?

4 Brett has £6 and 55p.

Aisha has £2 and 55p.

How much money do they have altogether?

5

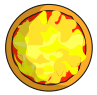

Annie and Alex are having pizza for lunch.

Tomato pizza	£5 and 40p
Vegetable pizza	£7 and 75p
Potato wedges	£1 and 79p
Cheese bites	£2 and 83p

a) Annie orders a tomato pizza and cheese bites.
How much does it cost?

b) Alex has £10

She wants to buy potato wedges and a vegetable pizza.

Does she have enough money?

Explain your answer.

6

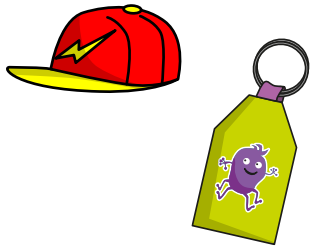

Mo buys a cap for £6 and 50p.

He also buys a key ring.

He spends £10 in total.

How much does the key ring cost?

7 Complete the bar models.

a)

£2 and 99p	£3 and 40p

b)

£1 and 99p	£3 and 99p

8

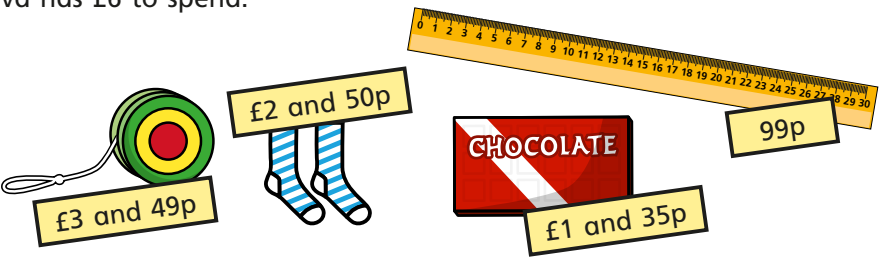

Eva has £6 to spend.

What can Eva buy?

Compare answers with a partner.

© White Rose Maths 2019