Area of irregular shapes

1 On the grid, the area of each square is 1 cm²

Estimate the area of each shape.

a)

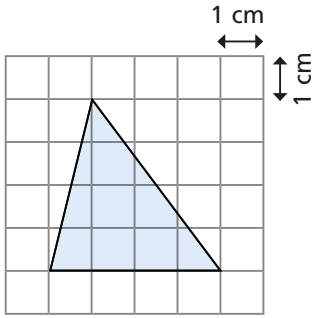

b)

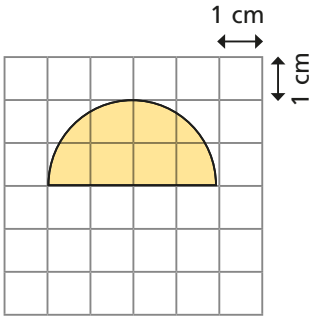

2 Mo draws two shapes on a cm² grid.

Estimate the area of each shape.

a)

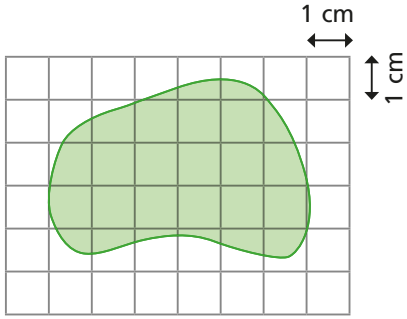

b)

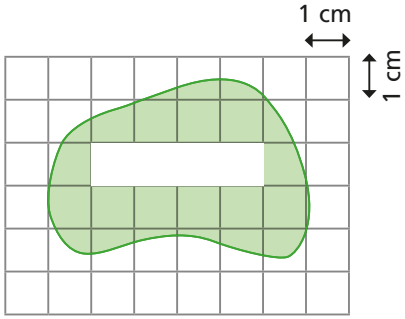

How did you estimate the area of b)?

Talk about it with your partner.

3

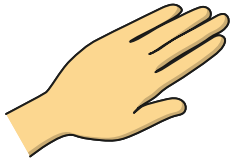

a) On a square grid, draw around your closed hand and estimate the area.

b)

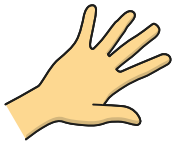

On a square grid, draw around your open hand and estimate the area.

c) Compare your estimates for a) and b). Do you notice anything?

4

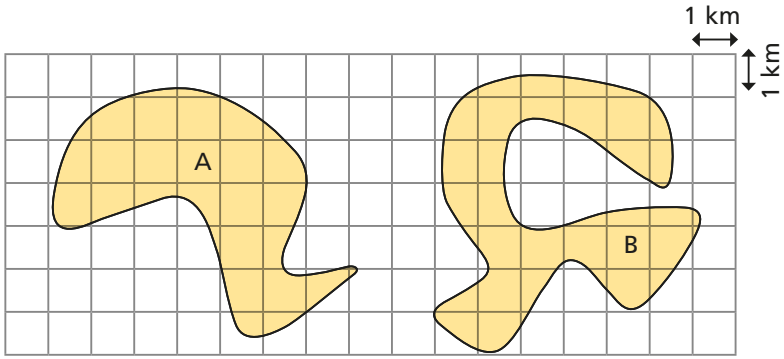

Here is the outline of two islands.

Each square represents 1 km² of land.

Which island has the greater area and how much greater is it?

5

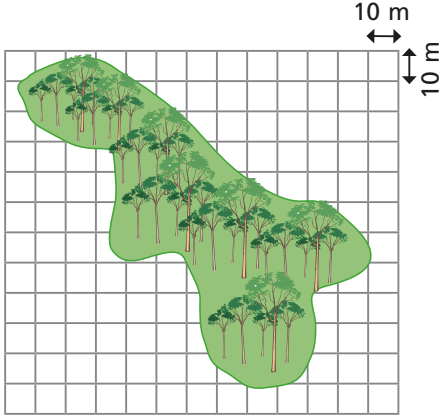

This is the outline of a large forest area.

Estimate the area of the forest.

© White Rose Maths 2019