Describing movement and turns

1

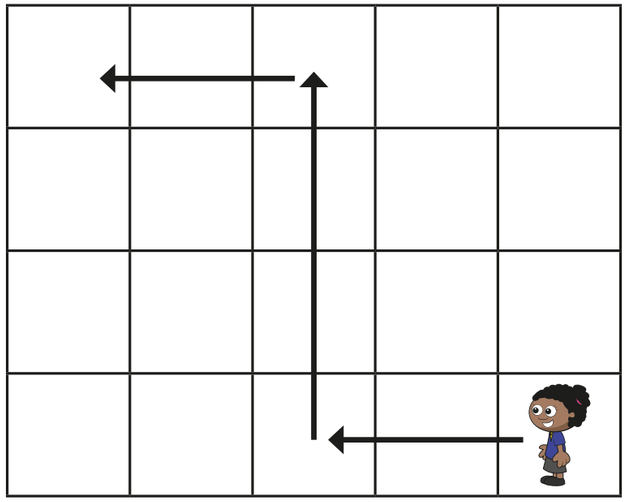

Whitney is moving around a grid.

Complete the sentences to describe Whitney's movement.

First, she walks ☐ squares forwards.

Then she turns _____ and walks ☐ squares forwards.

Then she turns _____ and walks ☐ squares forwards.

2

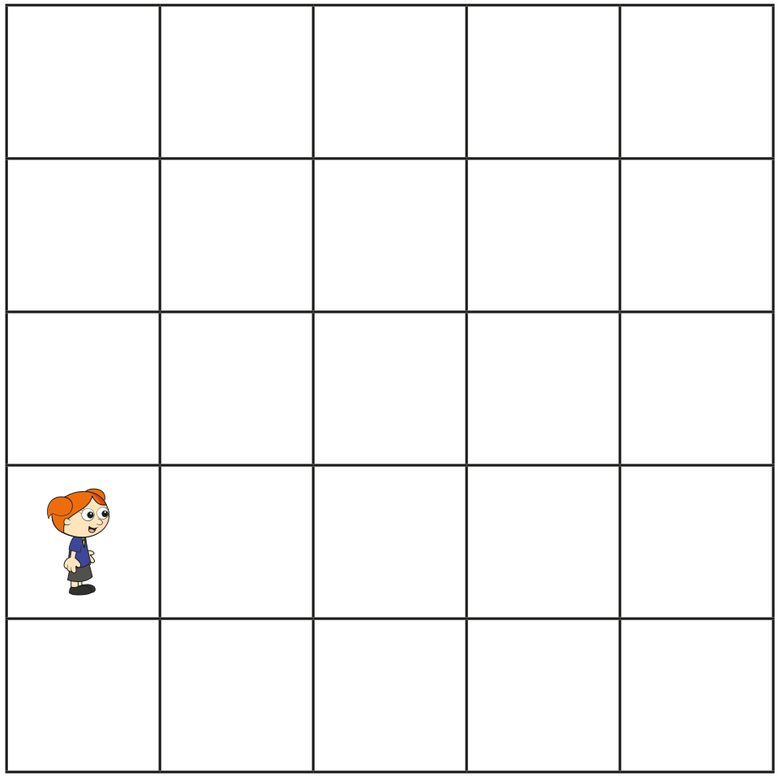

Alex is moving around a grid.

Draw arrows to show her movement.

- First, she walks 2 squares forwards.
- Then, she turns left and walks 3 squares forwards.
- Then she turns right and walks 2 squares forwards.

Could Alex have got there another way?

© White Rose Maths 2020

3

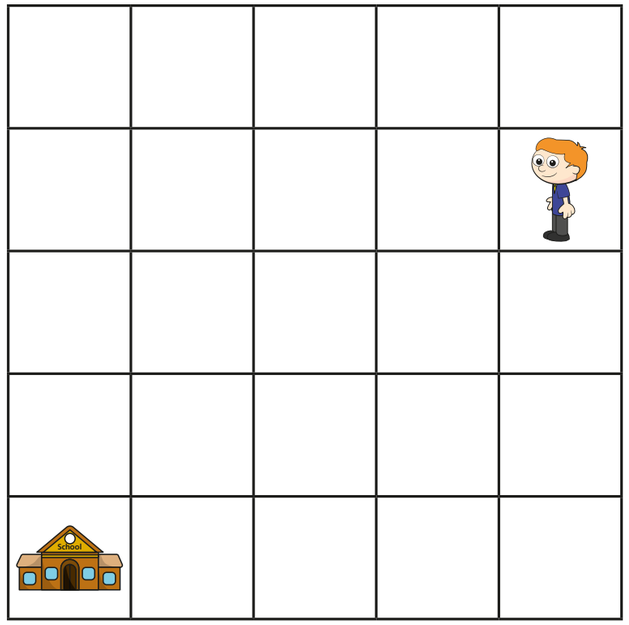

Ron is on his way to school.

a) Draw arrows to show the path Ron could take to school.

b) Describe the path to a partner.
Did you choose the same path for Ron?

4 Teddy and Amir are both facing the same way.

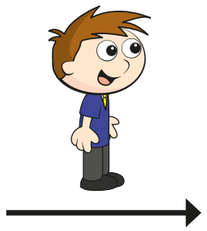

Teddy

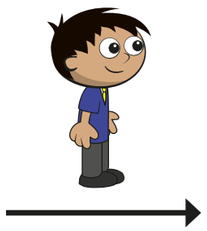

Amir

a) Teddy turns left.

Draw an arrow to show the way he is facing now.

b) Amir turns a quarter turn anticlockwise.

Draw an arrow to show the way he is facing now.

What do you notice?

5

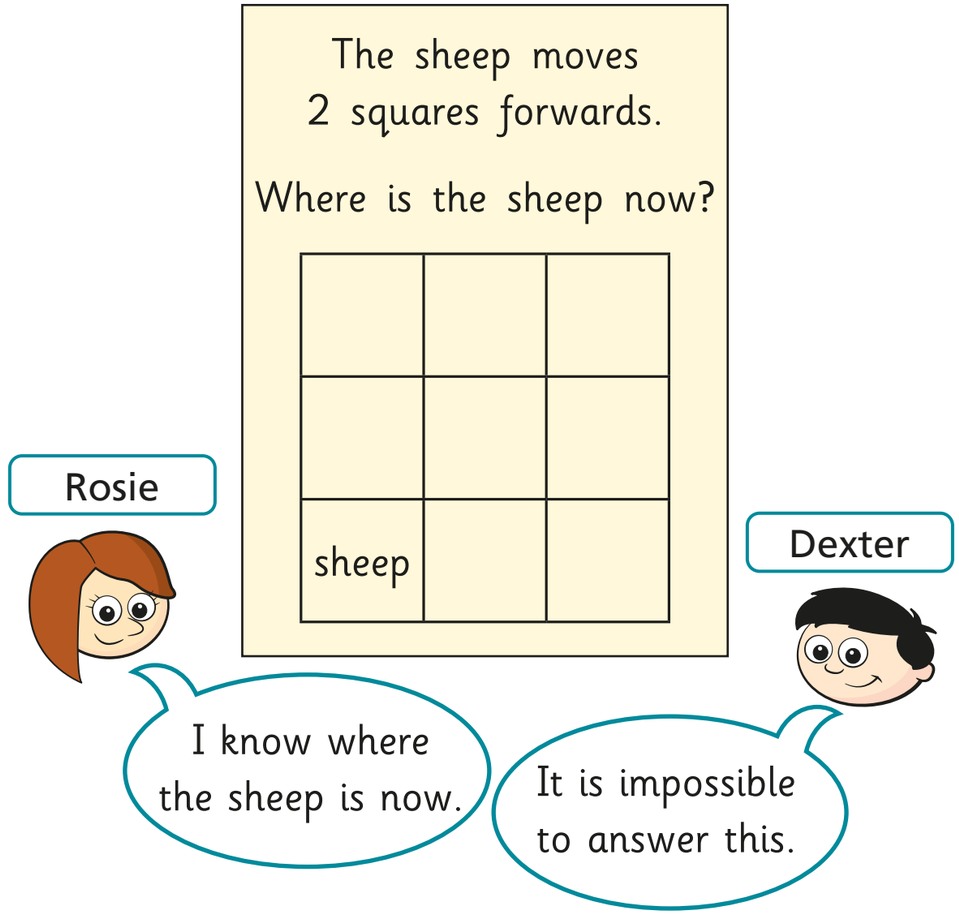

Rosie and Dexter are answering a question.

Who do you agree with? _____

Talk about it with a partner.

© White Rose Maths 2020