# Describing turns

**1** Match the picture to the turn.

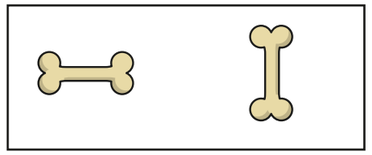

full turn

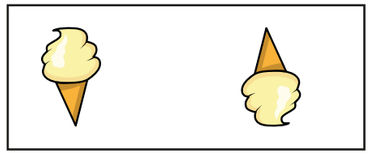

half turn

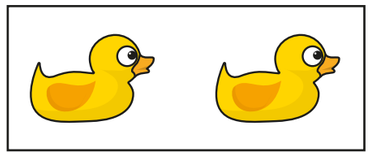

quarter turn

**2**

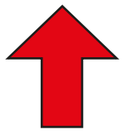

First, the arrow is pointing up.

Then, it turns half a turn.

**a)** Draw to show what the arrow looks like now.

**b)** Complete the sentence.

Now, the arrow is pointing _____.

**3** Match the picture to the turn.

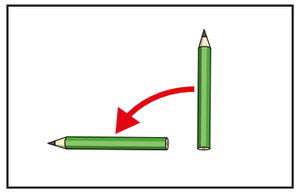

quarter turn clockwise

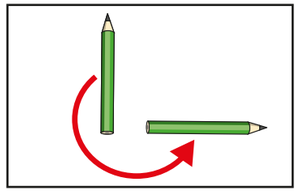

quarter turn anticlockwise

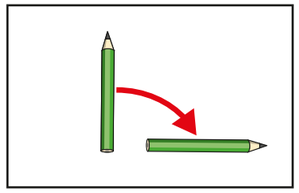

three-quarter turn clockwise

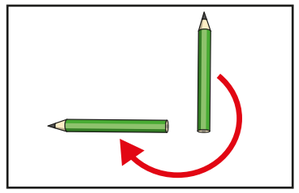

three-quarter turn anticlockwise

**4** Draw to show what the triangle will look like after each turn.

**a)**

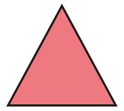

A quarter turn clockwise.

**b)**

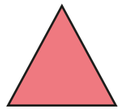

A three-quarter turn anticlockwise.

What do you notice?

© White Rose Maths 2020

**5** Choose words from the word bank to complete the sentences.

quarter | half | three-quarter

clockwise | anticlockwise

**a)**

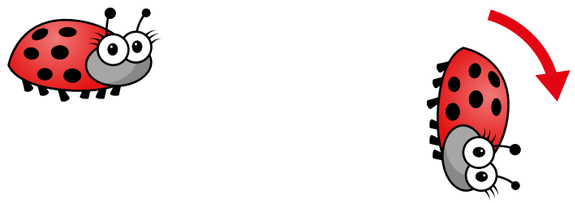

**before** **after**

The ladybird has turned a _____

turn _____.

**b)**

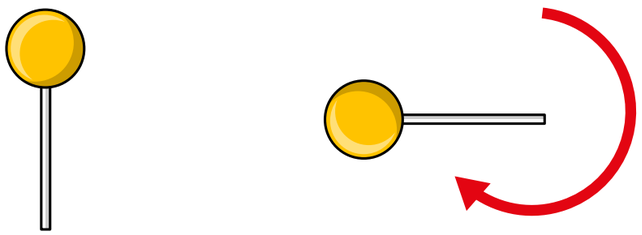

**before** **after**

The lollipop has turned a _____

turn _____.

**c)**

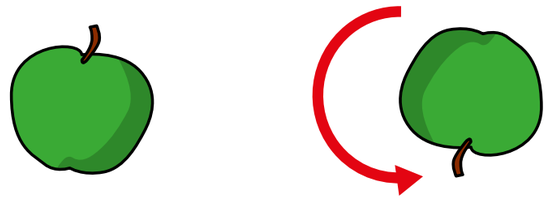

**before** **after**

The apple has turned a _____

turn _____.

**6**

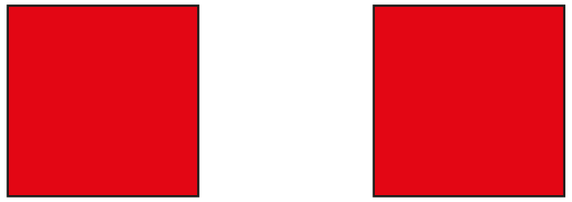

A square has been turned.

**before** **after**

Complete the sentence.

The square has turned a _____

turn _____.

Is there more than one answer?

© White Rose Maths 2020