Week 5 Money Challenges

Pick one to do each day.

Maths Mastery - Money

3.

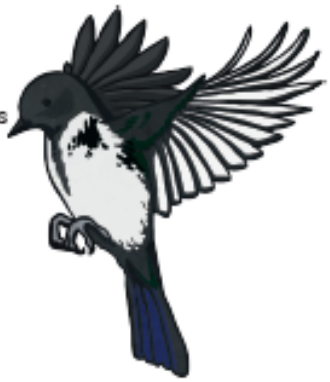

Maurice the magpie has been stealing again!

He has stolen 3 silver coins.

What different totals could the coins make?

Maths Mastery - Money

5.

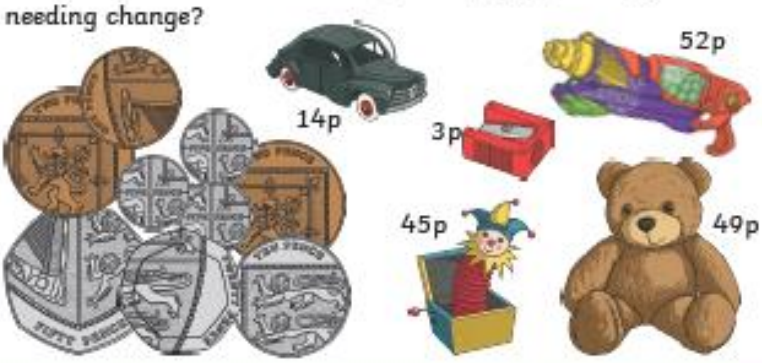

Freddie has these coins:

Which individual items could Freddie pay for exactly without needing change?

Maths Mastery - Money

4.

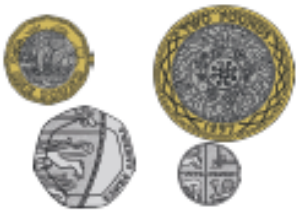

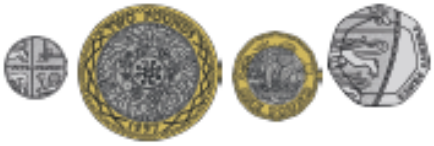

What is the most amount of money that can be made using:

a) 3 of these coins?
b) 4 of these coins?
c) 7 of these coins?

What is the least amount of money that can be made using:

d) 3 of these coins?
e) 4 of these coins?
f) 7 of these coins?

Maths Mastery - Money

1.

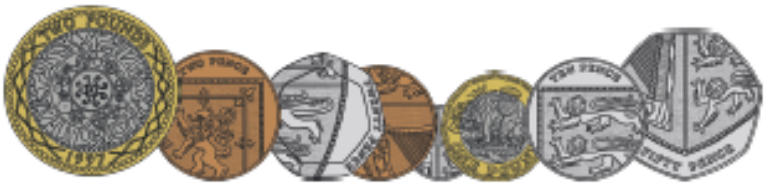

How many different ways can you make the total of £2.95?

You can use the same value coin more than once.

What is the least amount of coins you could use?

Maths Mastery - Money

6.

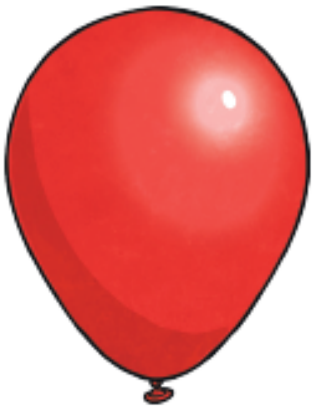

Ben bought a balloon.

He gave the shopkeeper six coins to pay for it.

What could Ben have paid for the balloon?

Look at your answers. Which ones are reasonable amounts to pay for a balloon?