Recognise a third

1

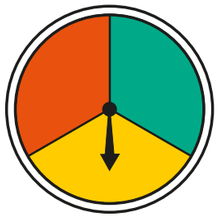

Use the words to complete the sentences.

$\frac{1}{3}$ three third

The spinner is split into _____ parts.

Each part is worth a _____.

This can be written as

2

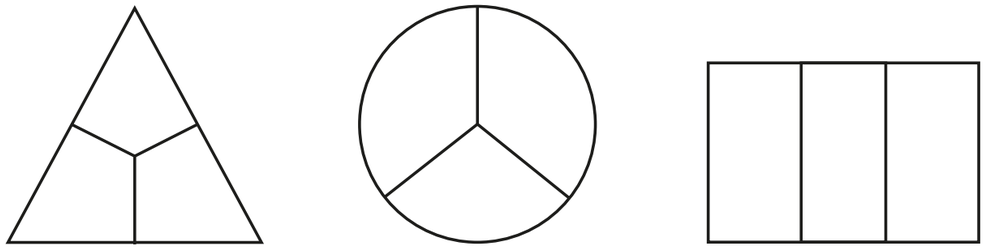

Colour $\frac{1}{3}$ of each shape.

3 Do the shapes have $\frac{1}{3}$ shaded?

Tick your answer.

a)

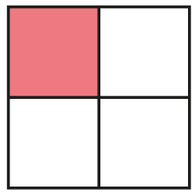

Yes ☐ No ☐

b)

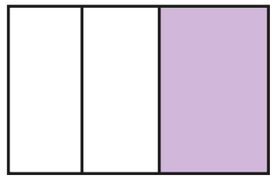

Yes ☐ No ☐

How did you work this out? Talk to a partner.

4 Tick the shapes that have $\frac{1}{3}$ shaded.

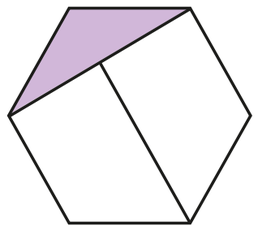

☐

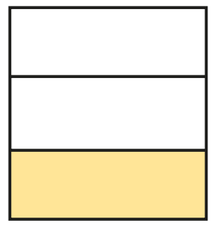

☐

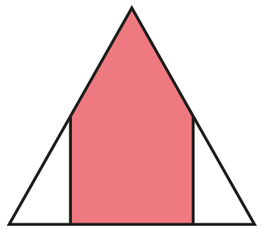

☐

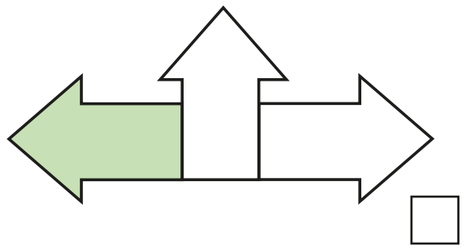

☐

© White Rose Maths 2019

5 Ron cuts up some fruit.

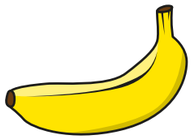
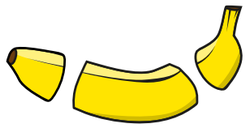

banana

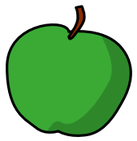
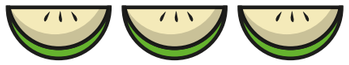

apple

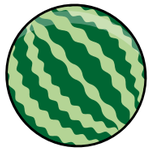
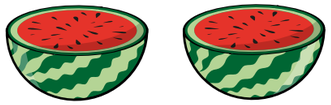

melon

a) Has the banana been cut into thirds?
How do you know?

_____

b) Which fruit has been cut into thirds?

_____

c) Which fruit has been cut into halves?

_____

6

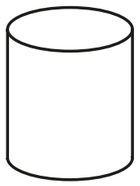

Draw lines to split the cylinder into thirds.

7

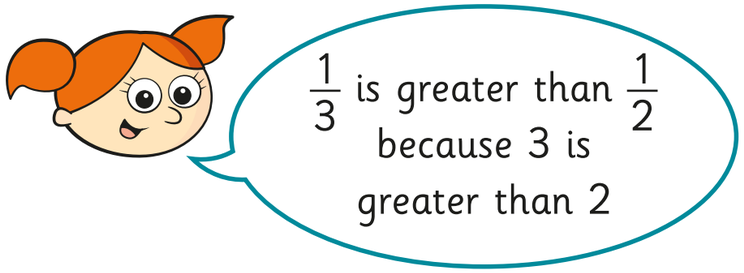

Is Alex correct? _____

Draw a picture to show your answer.

8 Only $\frac{1}{3}$ of each shape has been drawn.

Draw the whole shape in the box.

a)

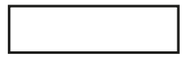

b)

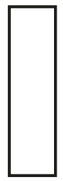

© White Rose Maths 2019